gridlocks – can you unlock the grid?

Apparatus diagrams 2

Before you answer the puzzle fill in the table of apparatus by linking the diagrams to the gaps in the table below.

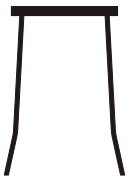

.....

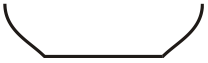

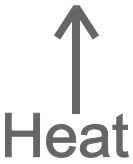

name	picture	diagram
gauze	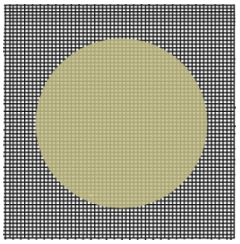	
tripod	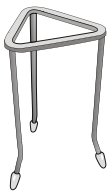	
Bunsen burner	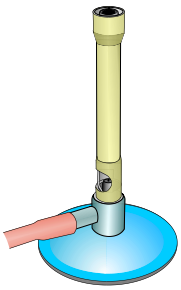	
evaporating dish	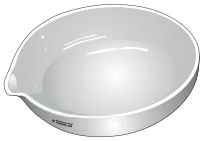	

ROYAL SOCIETY OF CHEMISTRY

This resource was downloaded from https://rsc.li/2TsXG6V

THE WOLFSON FOUNDATION

gridlocks – can you unlock the grid?

Gridlock 1

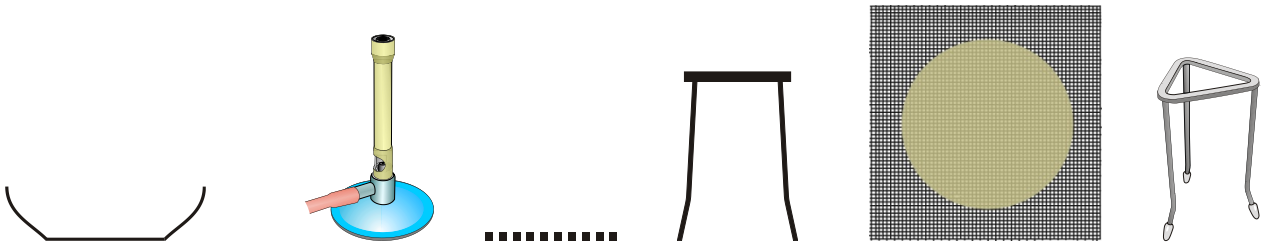

diagram name

Each row, column and 2 x 2 box contains a Bunsen burner, tripod, gauze and evaporating dish. Use your problem solving skills and the pictures below to fill in the blank boxes.

name		picture	
gauze			
	evaporating dish		
	Heat		gauze
		tripod	

ROYAL SOCIETY OF CHEMISTRY

This resource was downloaded from https://rsc.li/2TsXG6V

THE WOLFSON FOUNDATION

gridlocks – can you unlock the grid?

Gridlock 2

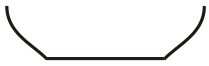

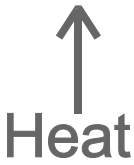

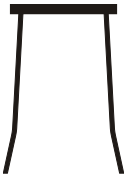

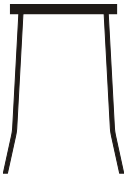

Each row, column and 2 x 2 box contains a tripod, Bunsen burner, gauze and evaporating dish.

name		diagram	
tripod			
		gauze	
	Heat		
diagram		name	

....

ROYAL SOCIETY OF CHEMISTRY

This resource was downloaded from
https://rsc.li/2TsXG6V

THE WOLFSON FOUNDATION

gridlocks – can you unlock the grid?

Apparatus diagrams 2 – answers

name	picture	diagram
gauze	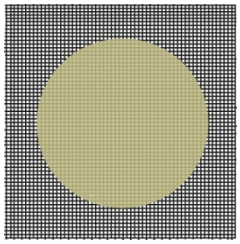	
tripod	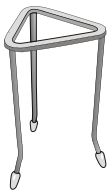	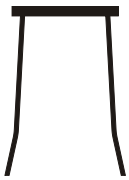
Bunsen burner	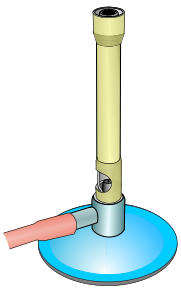	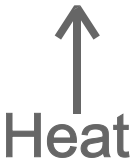
evaporating dish	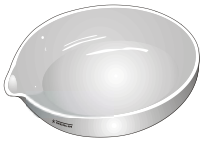	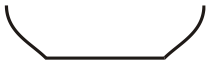

ROYAL SOCIETY OF CHEMISTRY

This resource was downloaded from https://rsc.li/2TsXG6V

THE WOLFSON FOUNDATION

gridlocks – can you unlock the grid?

Puzzle 1 – answers

name		picture	
gauze	tripod	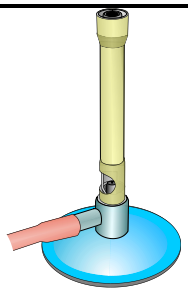	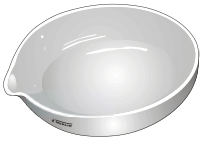
Bunsen burner	evaporating dish	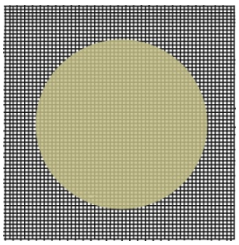	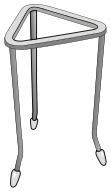
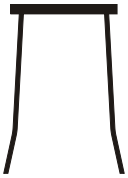	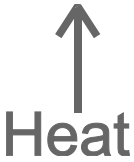	evaporating dish	gauze
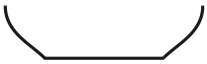	.....	tripod	Bunsen burner
diagram		name	

ROYAL SOCIETY OF CHEMISTRY

This resource was downloaded from https://rsc.li/2TsXG6V

THE WOLFSON FOUNDATION

gridlocks – can you unlock the grid?

Puzzle 2 – answers

name		diagram	
tripod	evaporating dish	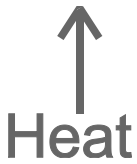	.....
Bunsen burner	gauze	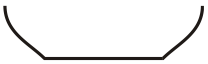	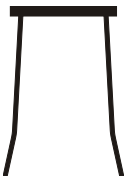
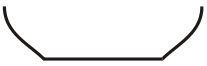	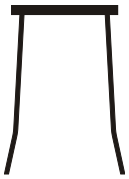	gauze	Bunsen burner
.....	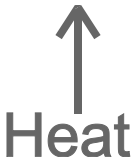	tripod	evaporating dish
diagram		name	

ROYAL SOCIETY OF CHEMISTRY

This resource was downloaded from https://rsc.li/2TsXG6V

THE WOLFSON FOUNDATION