gridlocks – can you unlock the grid?

Organic formulas 2

Before you answer the puzzles below fill in the table of alkanes:

name	molecular formula	structural formula	skeletal formula
propane	C_3H_8	$CH_3CH_2CH_3$	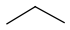
butane	C_4H_{10}	$CH_3CH_2CH_2CH_3$	
pentane			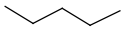
hexane			

Gridlock 1

Each row, column and 2 x 2 box contains information about the four alkanes listed above. Use your problem solving skills and the answers in the table above to fill in the blank boxes.

name		molecular formula	
	propane		C_6H_{14}
			C_3H_8
$CH_3CH_2CH_2CH_3$			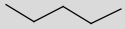
structural formula		skeletal formula	

ROYAL SOCIETY OF CHEMISTRY

This resource was downloaded from https://rsc.li/3e3LvXs

THE WOLFSON FOUNDATION

gridlocks – can you unlock the grid?

Gridlock 2

Each row, column and 2 x 2 box contains information about the four alkanes listed above.

name		molecular formula	
butane			C_3H_8
			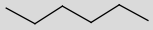
$CH_3(CH_2)_3CH_3$			
structural formula		skeletal formula	

Gridlock 3

Each row, column and 2 x 2 box contains information about the four alkanes listed above.

name		molecular formula	
butane			C_3H_8
	$CH_3(CH_2)_3CH_3$		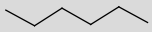
structural formula		skeletal formula	

ROYAL SOCIETY OF CHEMISTRY

This resource was downloaded from https://rsc.li/3e3LvXs

THE WOLFSON FOUNDATION