Ionic structure and bonding in rubies

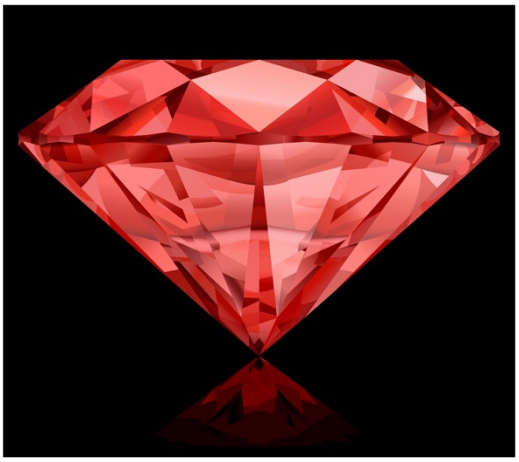

Rubies, like the one shown in the diagram, are valuable gemstones. They are used to make stunning jewellery, as well as being used as parts in watches and lasers.

Source: © Shutterstock

1 Rubies are mostly made up of the ionic compound aluminium oxide.

(a) Which of the following describes the structure of a ruby?

Circle the correct answer.

A giant covalent

B giant ionic

C metallic

D simple molecular

(b) Aluminium is in group 3. What is the charge on an aluminium ion?

Circle the correct answer.

A 1^+

B 2^+

C 3^+

D 4^+

© 2025 Royal Society of Chemistry

(c) What type of forces make the ionic bond between the aluminium ions and oxide ions?

_____

(d) Which of the following is most likely to be the melting point of a ruby crystal? Circle the correct answer.

A –100°C

B 0°C

C 100°C

D 2000°C

2

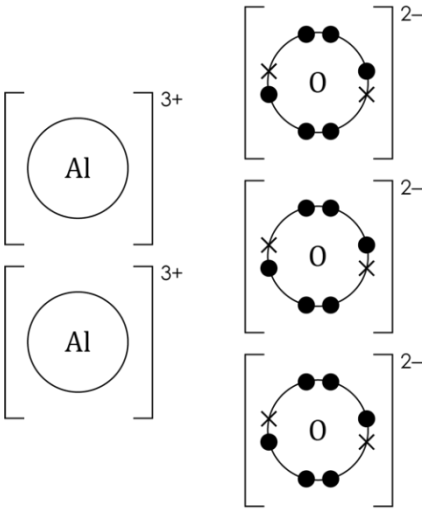

The dot and cross diagram shows the arrangement of electrons in aluminium oxide.

(a) What is the chemical formula of aluminium oxide?

_____

(b) The ions in aluminium oxide are arranged in a giant lattice. A giant lattice contains a large number of ions. Consider a small part of the lattice containing 20 aluminium ions. How many oxide ions will it have?

_____

© 2025 Royal Society of Chemistry

(c) Complete the table to show the electron configurations of the ions in aluminium oxide.

Element	Electronic configuration of atom	Electronic configuration of ion
aluminium	2, 8, 3	
oxygen	2, 6	

(d) Which noble gas has the same electron configuration as:

i. an aluminium ion?

_____

ii. an oxide ion?

_____

[Hint: use your periodic table]

3 (a) Calculate:

i. the relative formula mass, M_r, of aluminium oxide, Al_2O_3.

A_r aluminium = 27 A_r oxygen = 16

M_r Al_2O_3 = (2 × _____) + (3 × _____)

= _____ + _____

= _____

ii. the percentage by mass of aluminium in aluminium oxide, Al_2O_3.

Give your answer to one decimal place.

% of Al in Al_2O_3. = ——— × 100

= _____

© 2025 Royal Society of Chemistry

(b) A ruby weighs 0.20 g. Calculate the mass of aluminium it contains. Assume the ruby is pure aluminium oxide.
Give your answer to two decimal places.
Hint: Consider your answer to **question 3(a) ii**.

_____

_____

(c) Pure aluminium oxide crystals are colourless and clear. The ruby is red because it contains 0.05% chromium(III) oxide, Cr_2O_3, as an impurity.
Calculate the mass of chromium(III) oxide the 0.20 g ruby contains. Give your answer in grams.

_____

_____

Which question(s) did you get wrong? Why?

What will you do next time you're asked a similar question?

© 2025 Royal Society of Chemistry