gridlocks – can you unlock the grid?

Structure of the earth

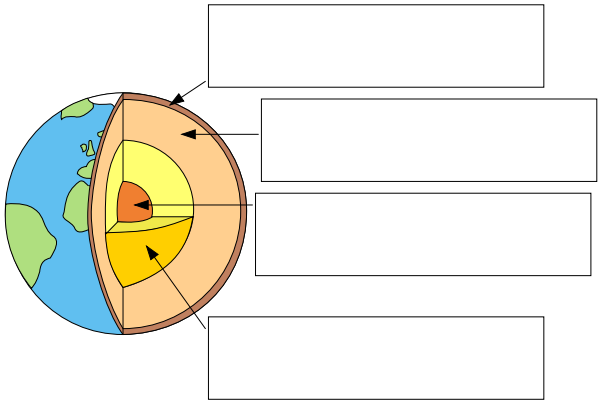

Before you answer the puzzles below label the diagram of the earth using:

mantle **inner core** **outer core** **crust**

Gridlock 1

Each row, column and 2 x 2 box contains the four parts of the earth either named or pointed to on the diagram. Add arrows and the names above to complete the boxes.

name		in the diagram	
mantle		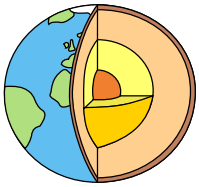	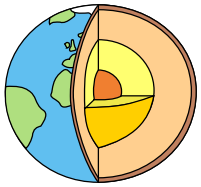
		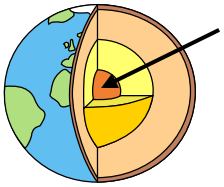	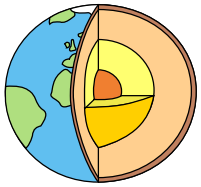
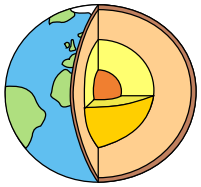	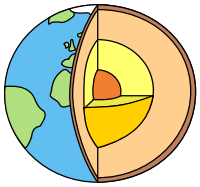	crust	
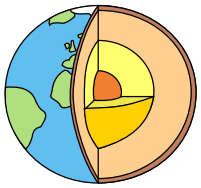	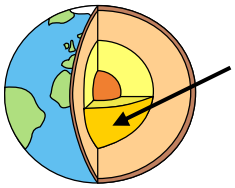		

in the diagram name

gridlocks – can you unlock the grid?

Gridlock 2

Each row, column and 2 x 2 box contains the four sections of the earth.

name		in the diagram	
	crust	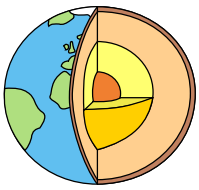	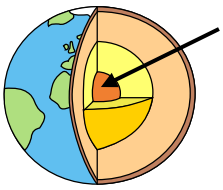
		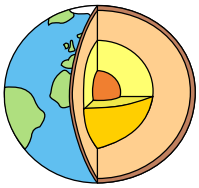	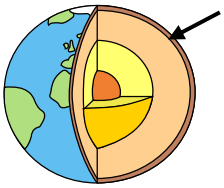
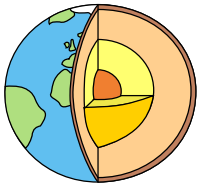	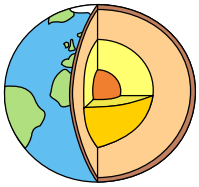		
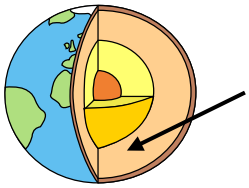	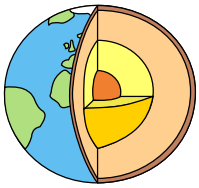		outer core
in the diagram		name	