gridlocks – can you unlock the grid?

Apparatus diagrams 4

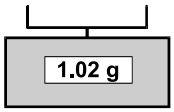

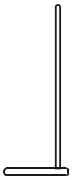

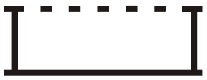

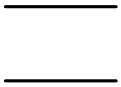

Before you answer the puzzle fill in the table of apparatus by linking the diagrams to the gaps in the table below.

name	picture	diagram
test tube rack	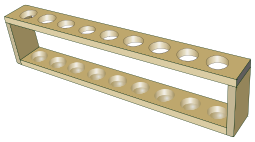	
balance	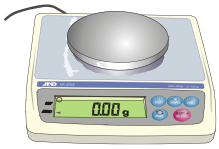	
stand	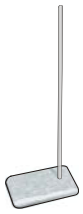	
clamp	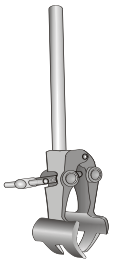	

ROYAL SOCIETY OF CHEMISTRY

This resource was downloaded from https://rsc.li/2TsXG6V

THE WOLFSON FOUNDATION

gridlocks – can you unlock the grid?

Gridlock 1

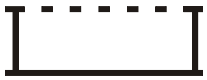

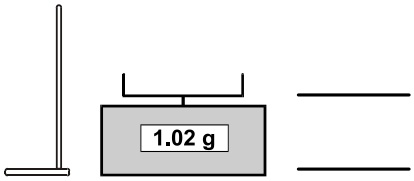

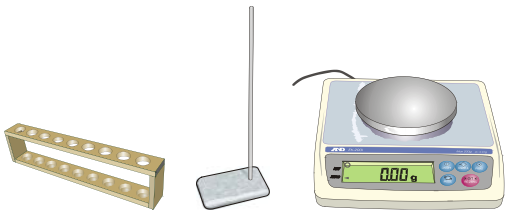

Each row, column and 2 x 2 box contains a balance, stand, test tube rack and clamp. Use your problem solving skills and the pictures below to fill in the blank boxes.

name		picture	
test tube rack			
	clamp		
			test tube rack
		balance	
diagram		name	

ROYAL SOCIETY OF CHEMISTRY

This resource was downloaded from
https://rsc.li/2TsXG6V

THE WOLFSON FOUNDATION

gridlocks – can you unlock the grid?

Gridlock 2

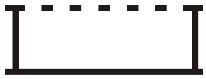

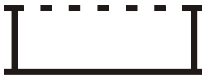

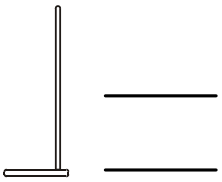

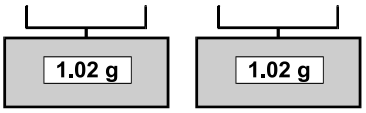

Each row, column and 2 x 2 box contains a balance, stand, test tube rack and clamp.

name		diagram	
balance			
		test tube rack	
diagram		name	

ROYAL SOCIETY OF CHEMISTRY

This resource was downloaded from
https://rsc.li/2TsXG6V

THE WOLFSON FOUNDATION

Apparatus diagrams 4 – answers

name	picture	diagram
test tube rack	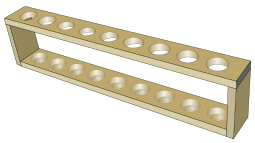	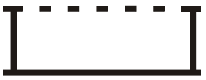
balance	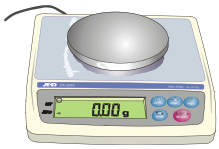	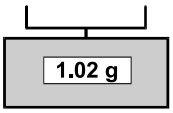
stand	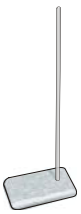	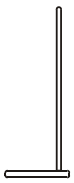
clamp	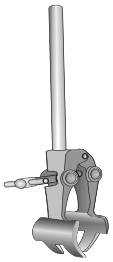	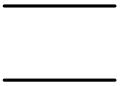

ROYAL SOCIETY OF CHEMISTRY

This resource was downloaded from https://rsc.li/2TsXG6V

THE WOLFSON FOUNDATION

gridlocks – can you unlock the grid?

Puzzle 1 – answers

name		picture	
test tube rack	balance	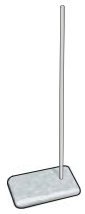	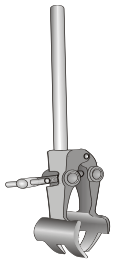
stand	clamp	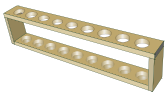	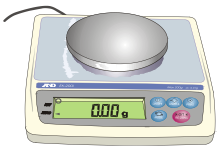
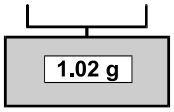	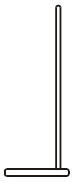	clamp	test tube rack
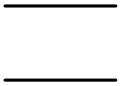	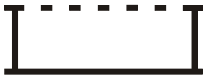	balance	stand
diagram		name	

ROYAL SOCIETY OF CHEMISTRY

This resource was downloaded from https://rsc.li/2TsXG6V

THE WOLFSON FOUNDATION

gridlocks – can you unlock the grid?

Puzzle 2 – answers

name		diagram	
balance	clamp	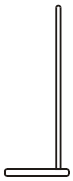	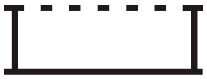
stand	test tube rack	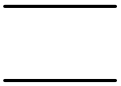	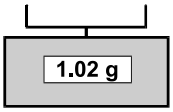
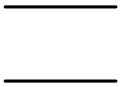	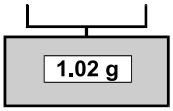	test tube rack	stand
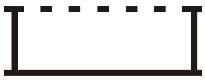	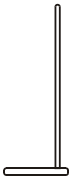	balance	clamp
diagram		name	

ROYAL SOCIETY OF CHEMISTRY

This resource was downloaded from https://rsc.li/2TsXG6V

THE WOLFSON FOUNDATION